Printed Pages: 4 NAR-204

(Following Paper ID and Roll No. to be filled in your Answer Books)

Paper ID : 181209 Roll No. | | | | | | | | | | |

B. Arch.

Theory Examination (Semester-II) 2015-16

ARCHITECTURAL DRAWING-II

Time : 3 Hours *Max. Marks : 100*

Note : 1. Attempt all sections.

2. Marks are written against each Question.

Section-A

Q1. (a) Write the short cut keys for the following commands: (10)

a. Multiline

b. Hatch Edit

c. Write Block

d. Copy

e. Champher

2505/135/29/725

www.uptunotes.com

(b) OSNAP is used for- (2)

(c) Why we give the limits before start drafting the any drawing in autocad- (2)

(d) Give the command to rotate an object- (2)

(e) Give the command for undoes the last operation- (2)

(f) Give the difference between L and XL commands in auto-cad- (2)

Section-B

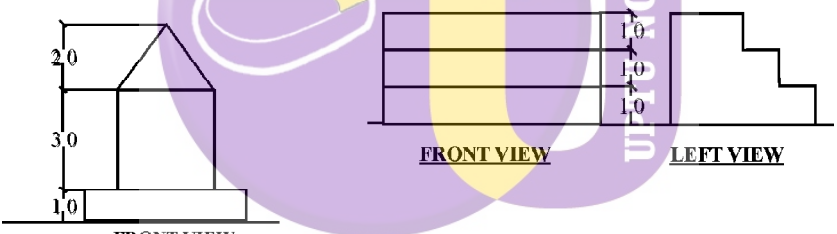

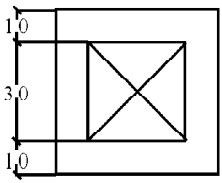

PLAN

Figure-1

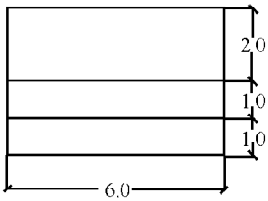

PLAN

Figure-2

www.uptunotes.com

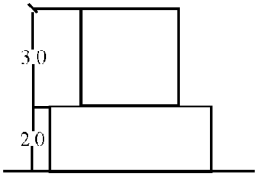

FONRT VIEW

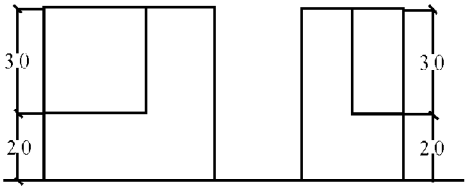

FONRT VIEW LEFT VIEW

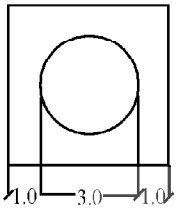

PLAN

Figure-3

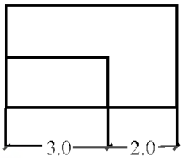

PLAN

Figure-4

Question 2 is compulsory. Attempt question 3 or 4. **(50)**

Q2. Draw Isometric of the any three of the above figures. (30)

Q3. Draw One point perspective of figure 1 and figure 2. (20)

Q4. Draw Two point perspective figure 1 and figure 2. (20)

Section-C

Q5. Draw one point or two perspective of the Figure 5. (30)

www.uptunotes.com

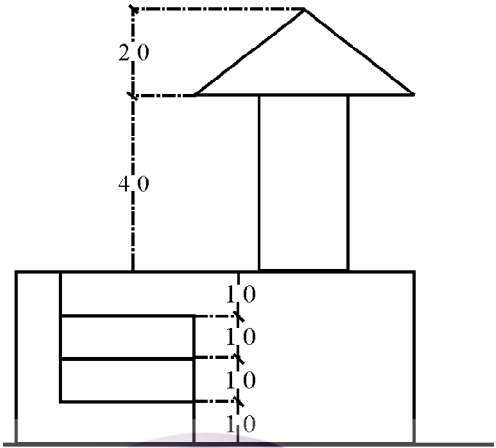

FRONT VIEW

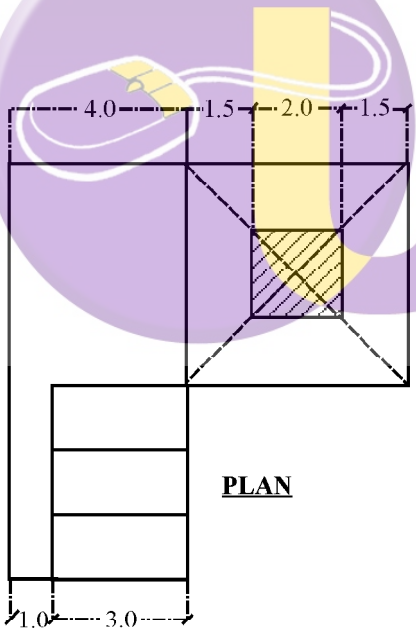

PLAN

Figure 5

www.uptunotes.com